FINGERPRINTS

Below are shown the fingerprints of the sinners. Identify these with the given fingerprints of volunteers claiming themselves innocent. Proof the liars wrong!

1.1

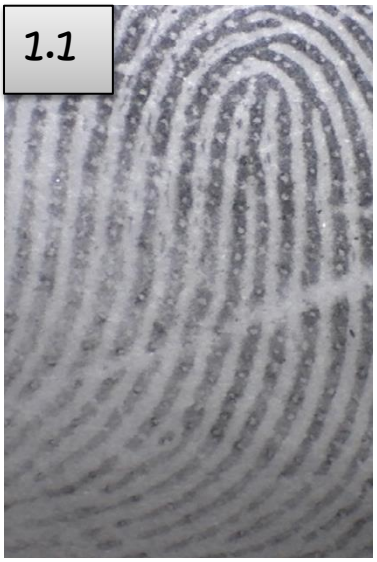

1.2

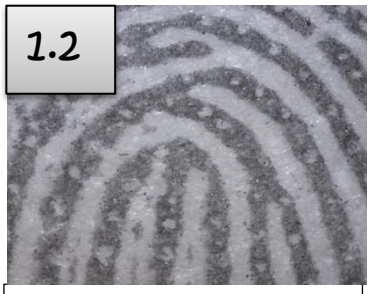

1. ZOOM

Displaying the upper part in the mid of the finger.

1.3

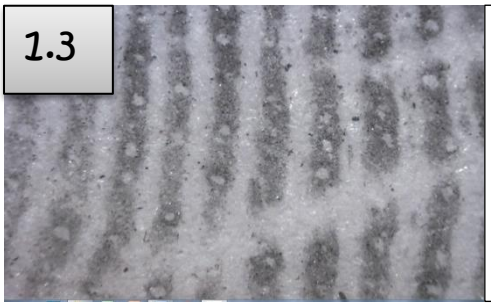

2. ZOOM

Displaying the two scars in the right of the thirst picture

2.1

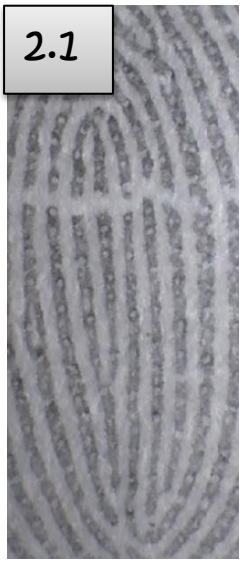

2.2

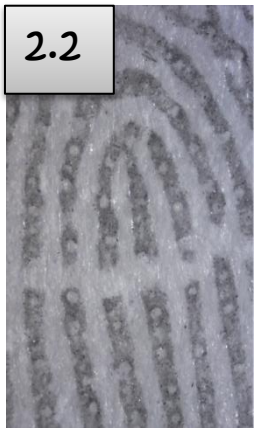

To the right two zooms of the middle of the finger are displayed

2.3

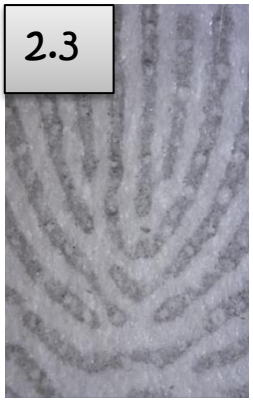

Types of fingerprints:

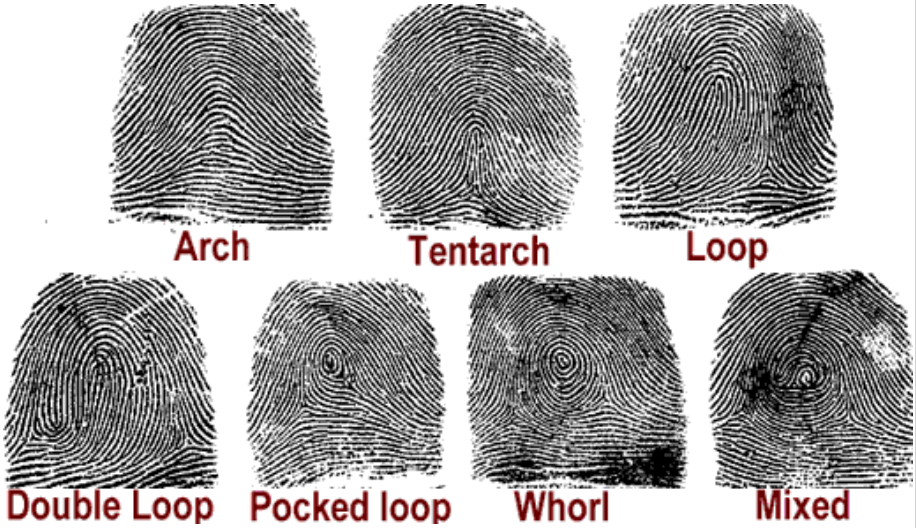

Questions:

How many of the given fingerprints have loops and double loops?

nr. singl:_____ & nr. dbl:_____.

Which of the given fingerprints (A to J) belongs to the sinners?

_____ & _____.

You can try to analyze your own fingerprint and use the microscope to see